Name: _____

Decimals: Hundredths

Write the decimal <u>and</u> the fraction shown by each square.

a.

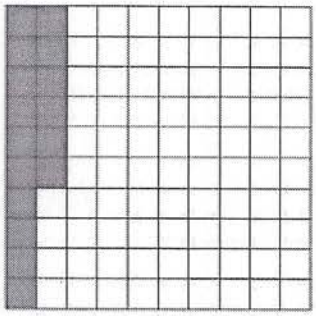

_____

b.

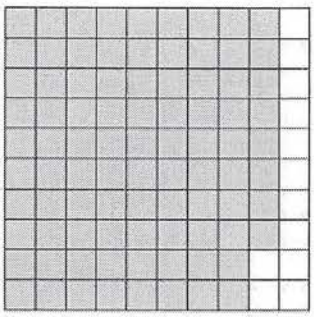

_____

c.

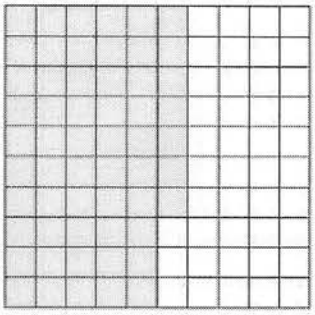

_____

d.

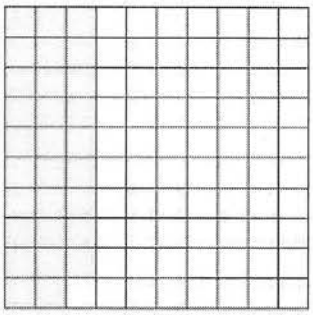

_____

e.

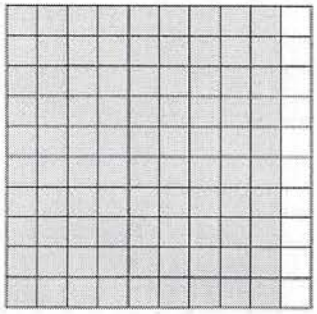

_____

f.

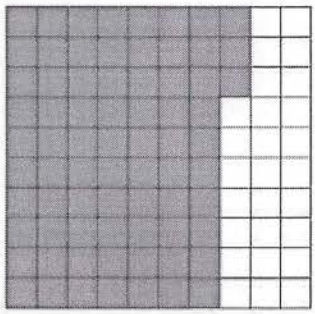

_____

g.

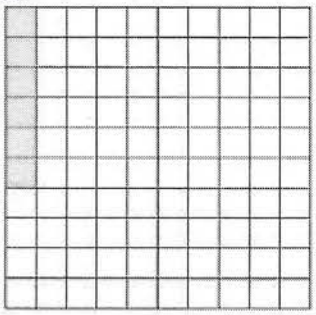

_____

h.

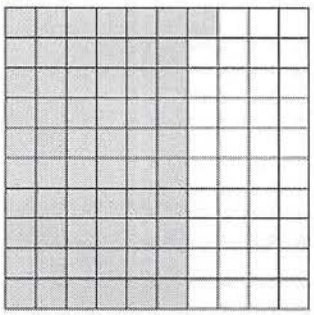

_____

i.

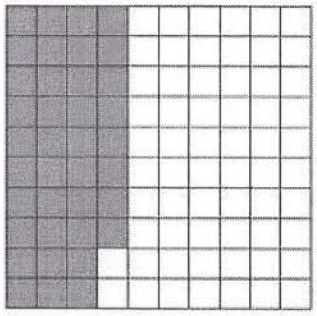

_____

j.

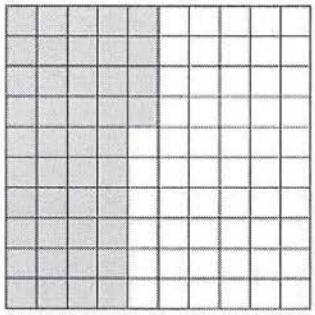

_____

k.

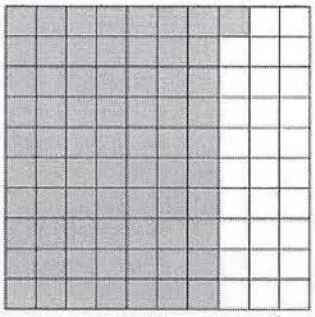

_____

l.

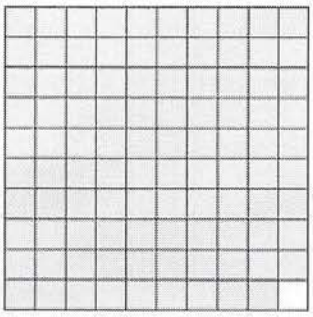

_____

ANSWER KEY

Decimals: Hundredths

Write the decimal and the fraction shown by each square.

a.

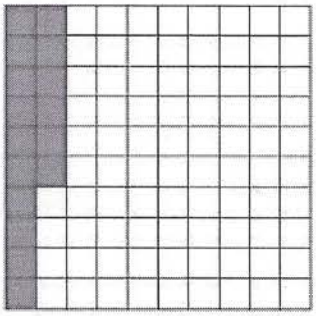

0.16 16/100

b.

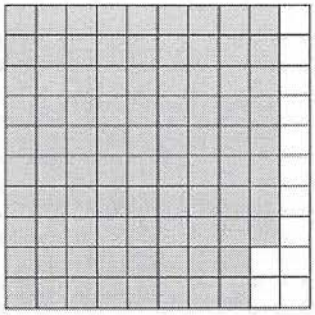

0.88 88/100

c.

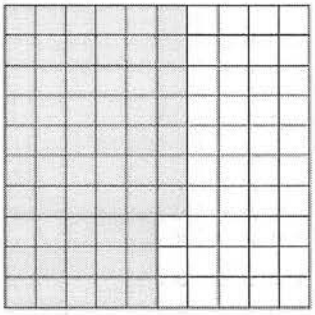

0.57 57/100

d.

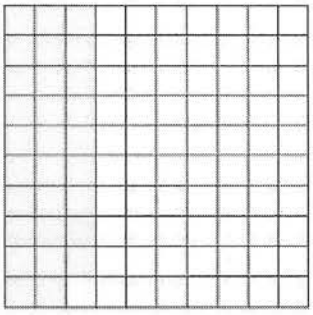

0.29 29/100

e.

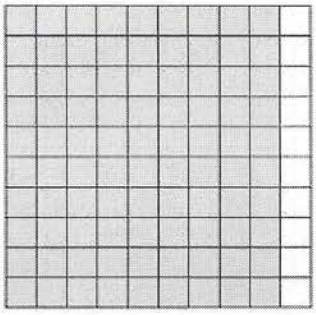

0.90 90/100

f.

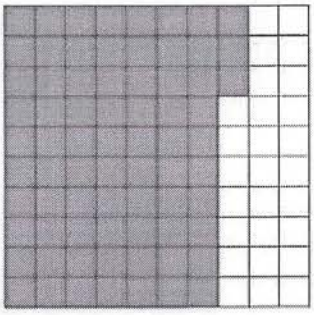

0.73 73/100

g.

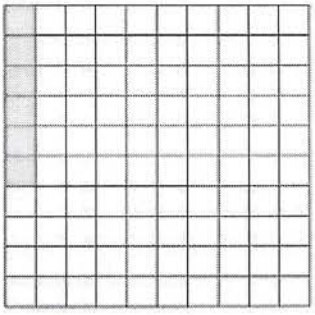

0.06 6/100

h.

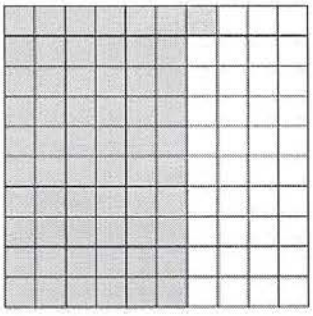

0.61 61/100

i.

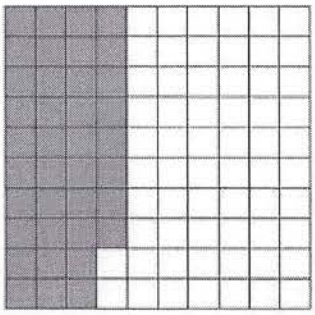

0.38 38/100

j.

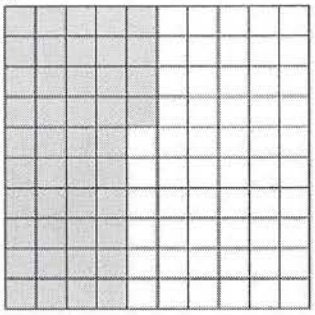

0.44 44/100

k.

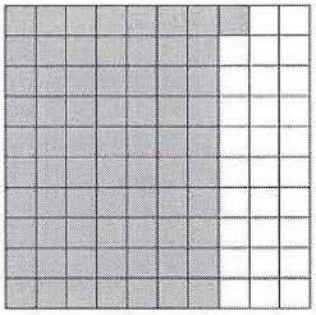

0.71 71/100

l.

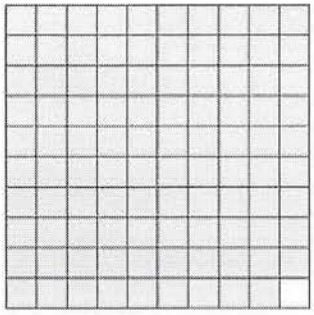

0.99 99/100